Comparing Inches and Centimeters Name:_____

Common Core: 2.MD.1

<u>Supplies:</u> Centimeter and Standard Units Rulers

<u>Instructions:</u> About how long is each line? Fill in the chart below.

Line	Length (in.)	Length (cm)
		Closest to: _____
		Closest to: _____
		Closest to: _____
		Closest to: _____
		Closest to: _____
		Closest to: _____
		Closest to: _____
		Closest to: _____