MR. NUSSBAUM
LEARNING + FUN

Provinces or States?

Whereas the United States has states, Canada has provinces. Can you tell the states or province by shape? First, determine if the shape below is a state or province, then, see if you can figure out the exact identify of each state or province below. The first example is done for you.

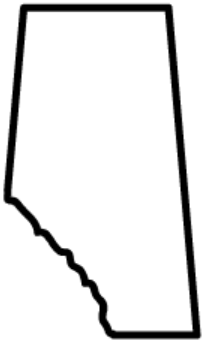	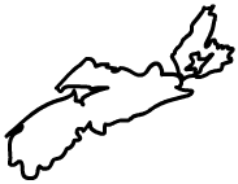	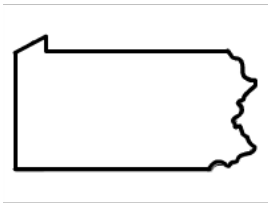	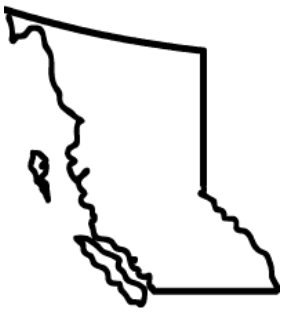
Province	State | Province	State | Province	State | Province
Alberta			
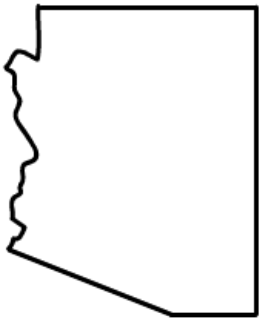	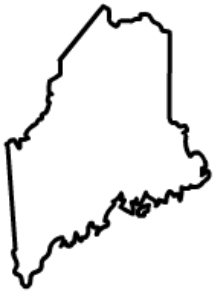	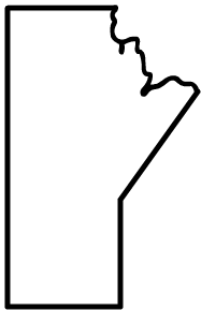	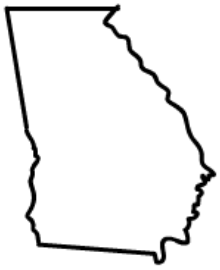
State | Province	State | Province	State | Province	State | Province
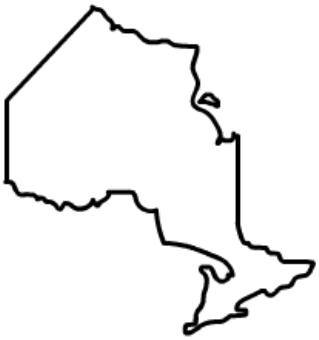	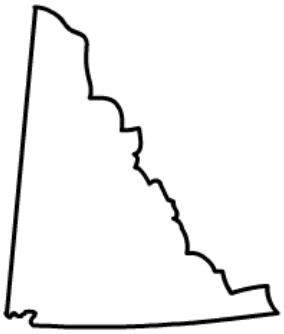	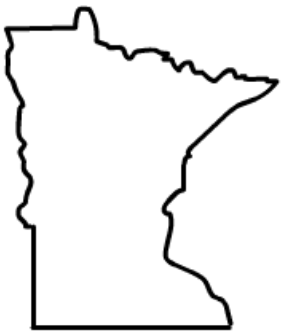	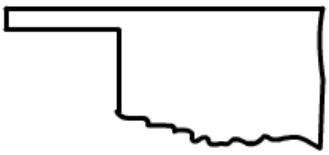
State | Province	State | Province	State | Province	State | Province

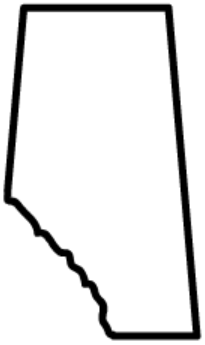	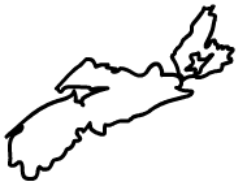	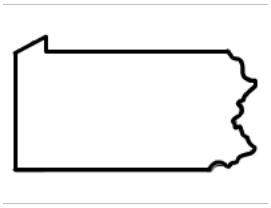	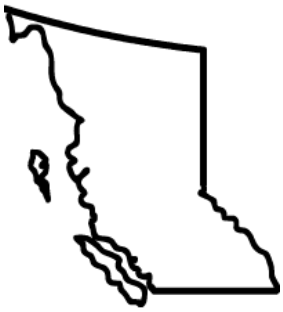
Province	Province	State	Province
Alberta	Nova Scotia	Pennsylvania	British Columbia
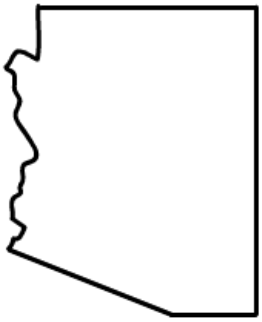	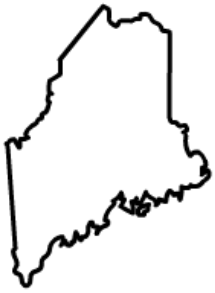	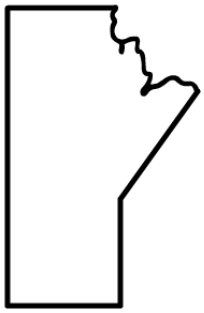	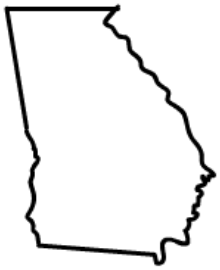
State	State	Province	State
Arizona	Maine	Manitoba	Georgia
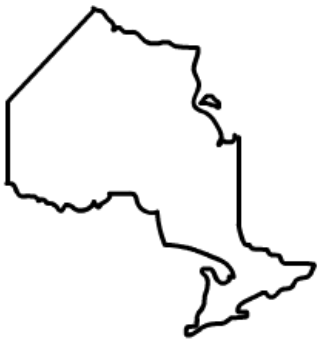	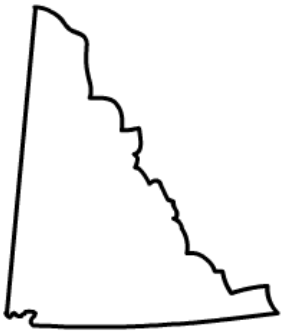	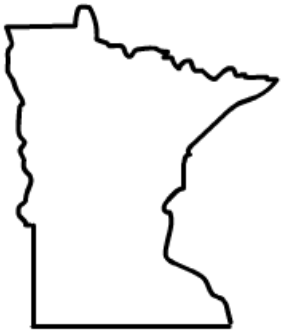	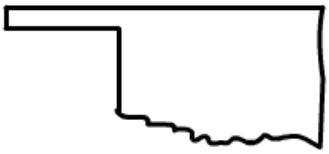
Province	Province	State	State
Ontario	Yukon Terr.	Minnesota	Oklahoma